November 7 - Daily Quiz 1

Draw a picture of a t-rex driving a car.

*** No calculators today!

November 8 - Daily Quiz 2

Solve for x:

1.

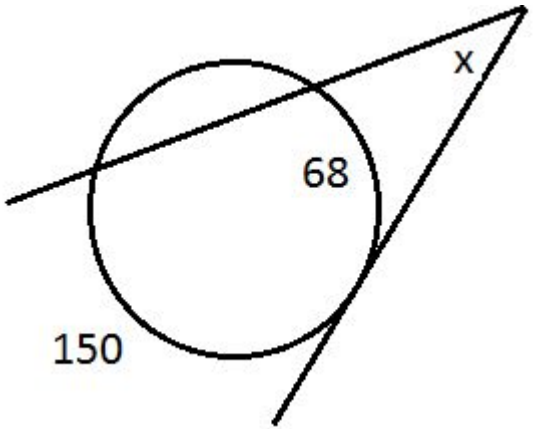

2.

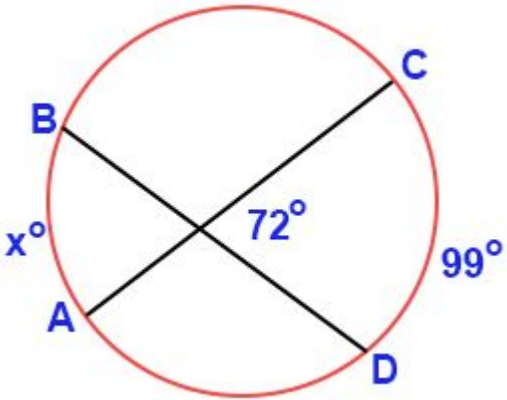

November 9 - Daily Quiz 3

Solve for x.

1.

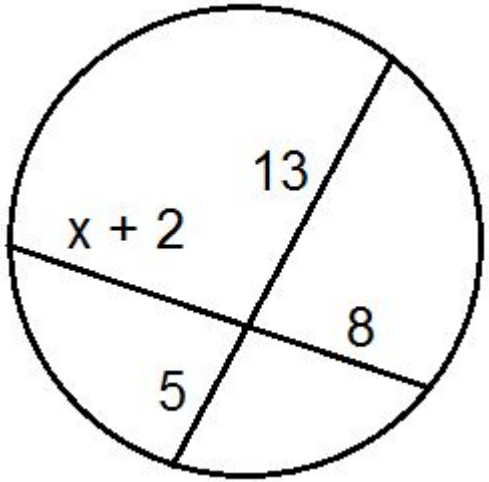

2.

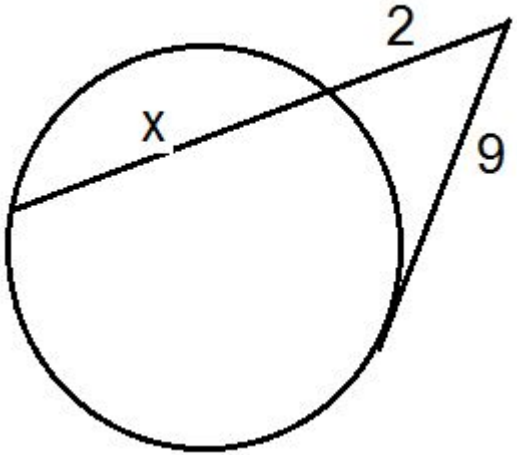

November 13 - Daily Quiz 4

Determine the center and radius:

1. $(x + 3)^2 + (y - 2)^2 = 4$ 2. $(x + 4)^2 + y^2 = 49$

Write the equation of the circle given:

3. center: (9, 5) radius: 8 4. center: (−7, −1) radius: 3

November 14 - Daily Quiz 5

Determine the center and radius of:

$$x^2 + y^2 + 6x - 2y - 54 = 0$$