Arcs and Angles of Circles worksheet

Find the measure of the indicated arc or angle.

1

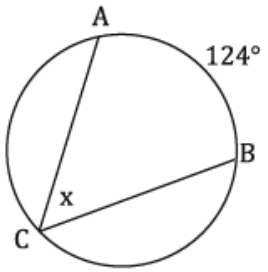

2

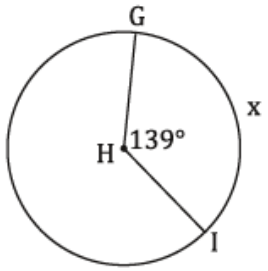

3

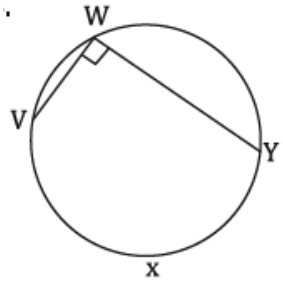

4

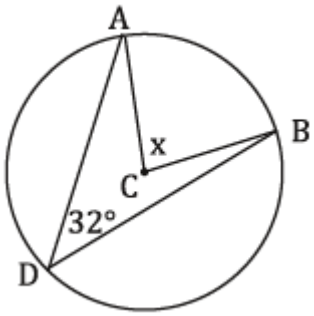

5

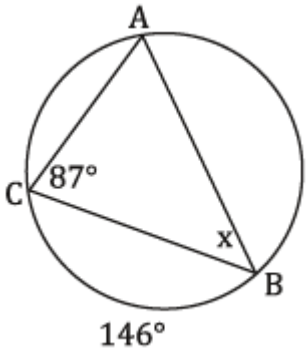

6

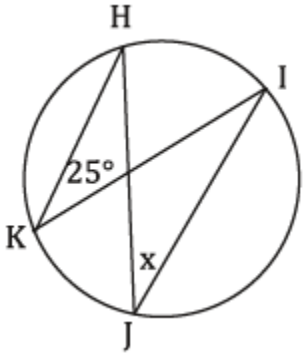

7

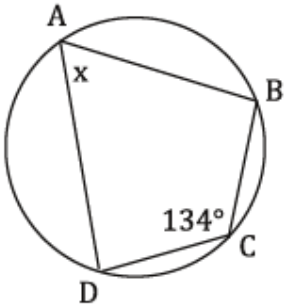

8

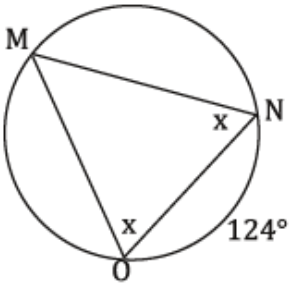

9

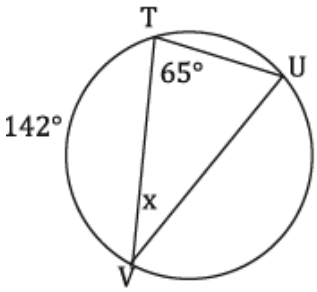

10

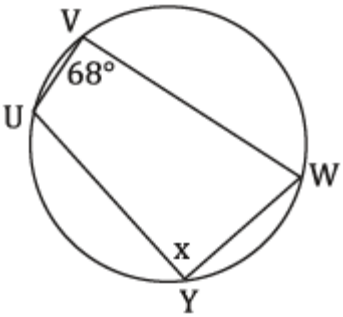

11

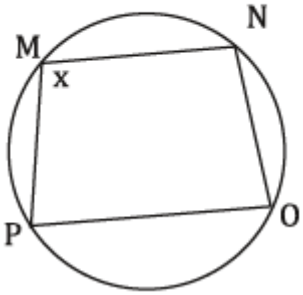

$m\widehat{PMN}=182°$

12

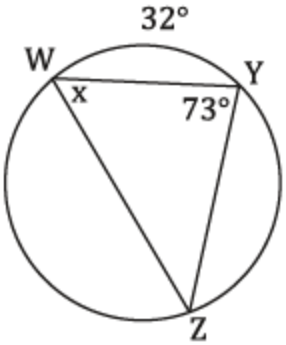